MOTHERCARE PREPARATORY SCHOOLS

HOLIDAY WORK (ONE)

MIDDLE CLASS

NUMERACY

Name: _____**Stream:**_____

1. Copy and learn the numbers.

1	2	3	4	5

6	7	8	9	10

11	12	13	14	15

16	17	18	19	20

2.

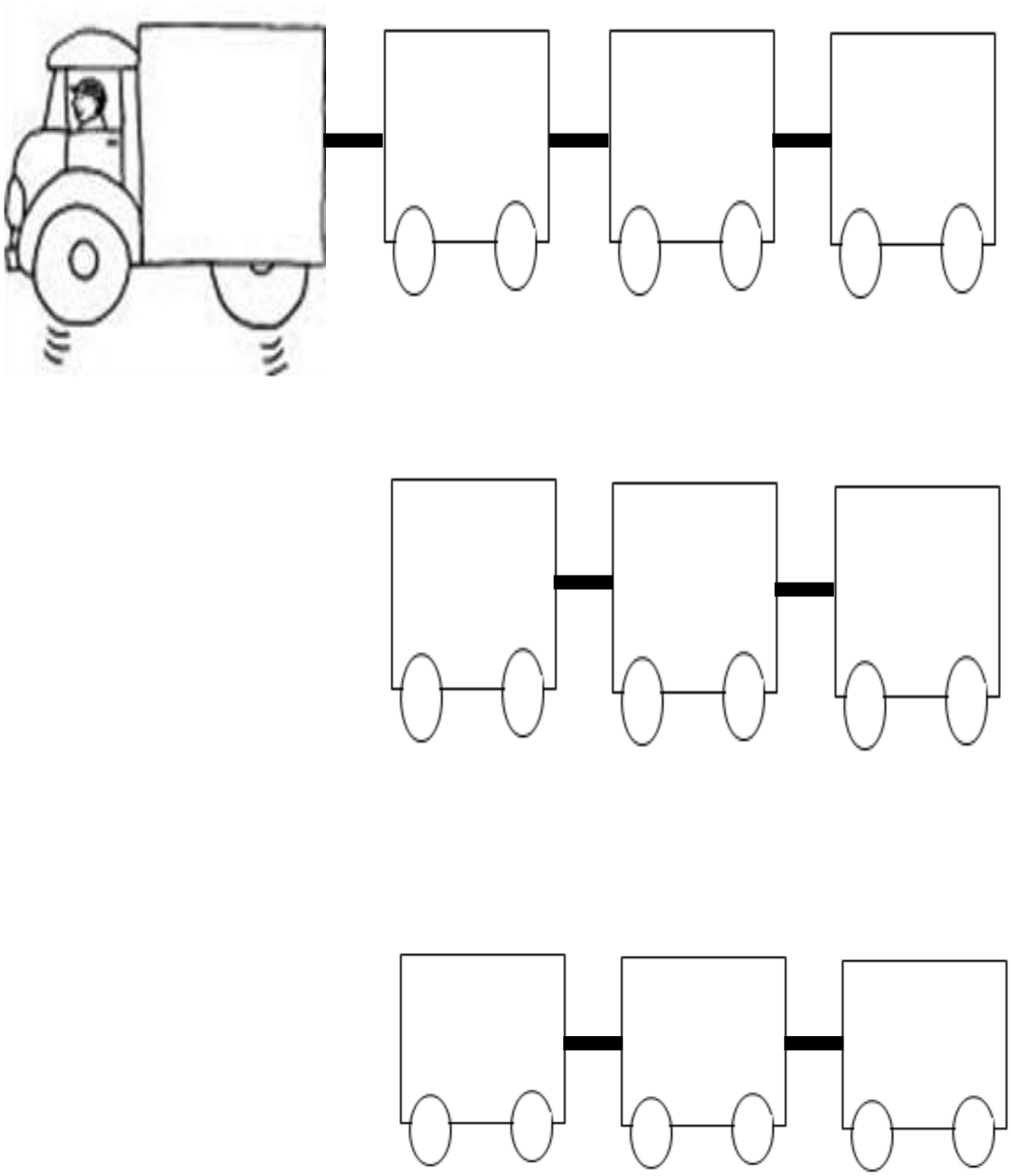

Write 1 - 10 in the train.

3. Count the lollipops and write the number.

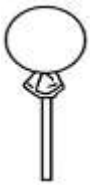 = ☐

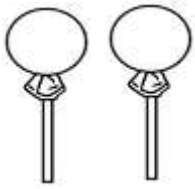 = ☐

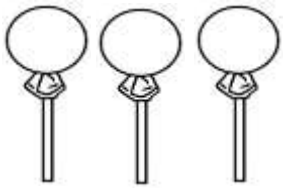 = ☐

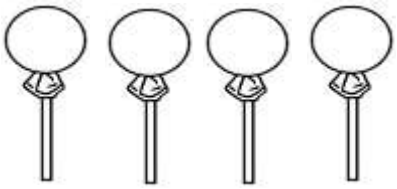 = ☐

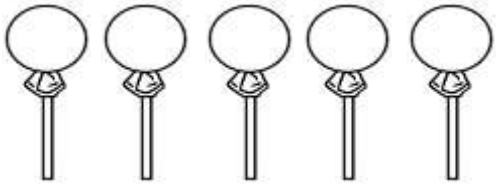 = ☐

4. Count and write the number.

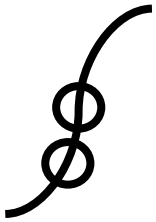 = **2**

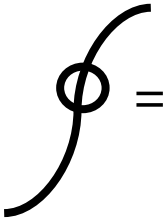 = ☐

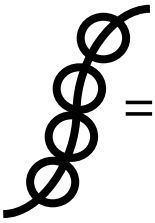 = ☐

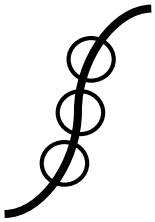 = ☐

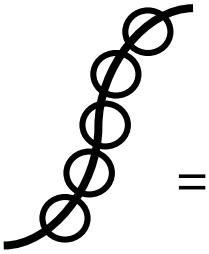 = ☐

5. Draw beads for the number.

5 = 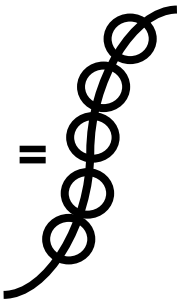

3 = 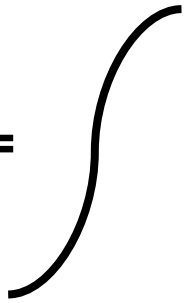

4 = 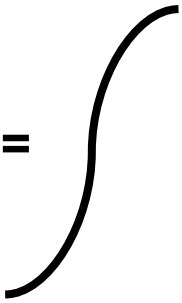

2 = 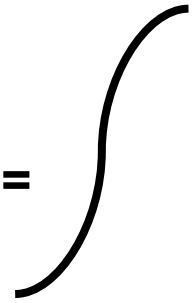

1 = 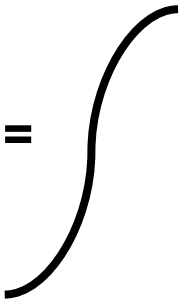

6 = 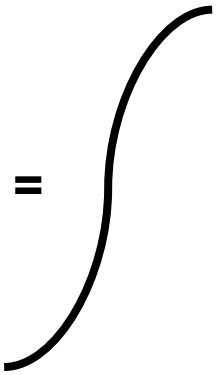

6.

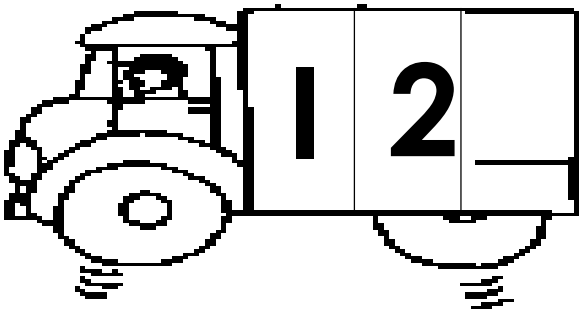

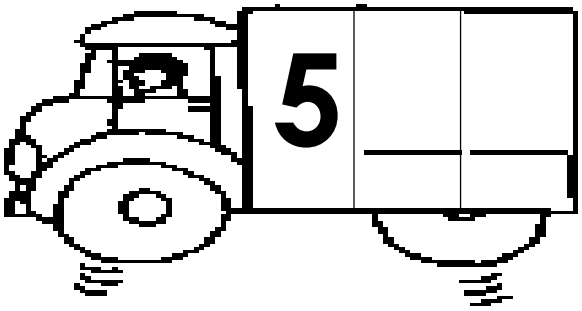

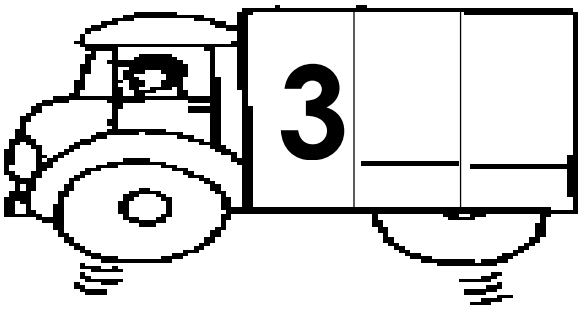

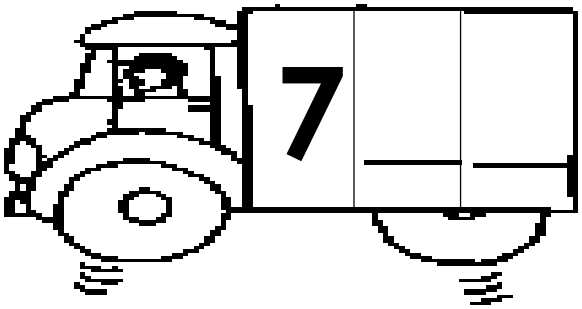

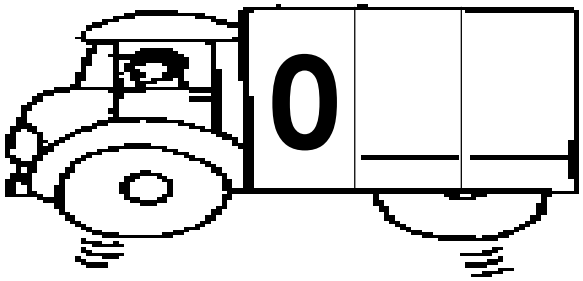

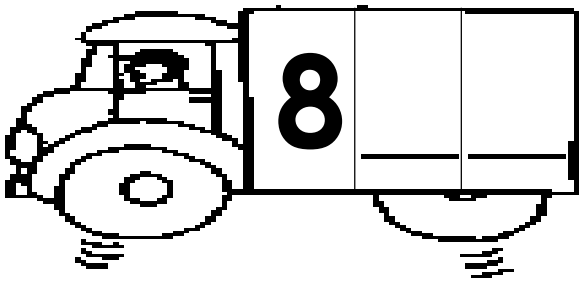

What number comes after?

7.

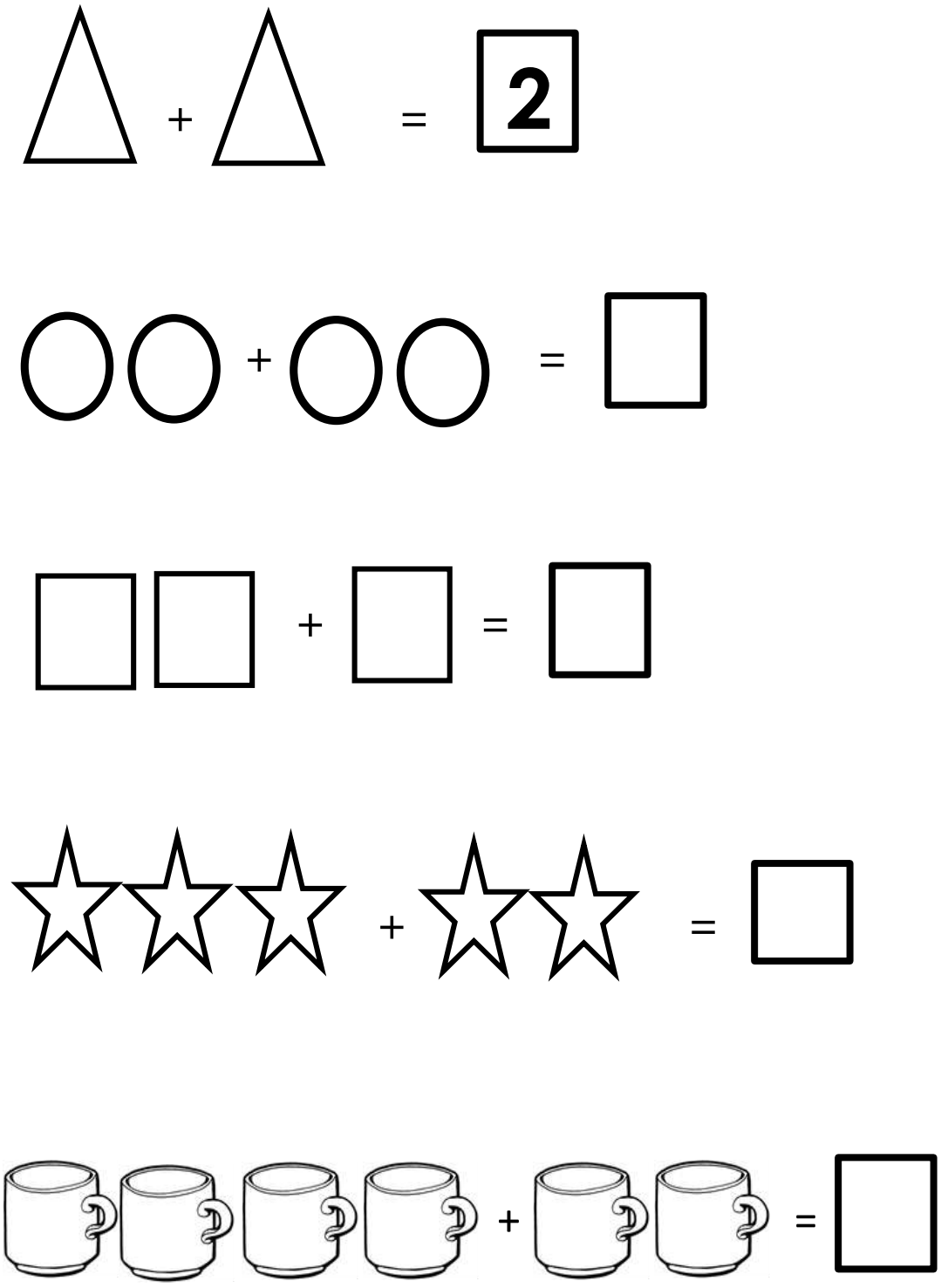

Count together and write.

8. Spell and copy.

2 one ___ _____	2 two ___ _____
3 three ___ _____	4 four ___ _____
5 five ___ _____	6 six ___ _____
7 seven ___ _____	8 eight ___ _____

9. Complete number names and copy.

one	on__	_____
zero	z__r__	_____
two	tw__	_____
three	thr__ __	_____
four	f__ __r	_____
five	f__ v__	_____

9.

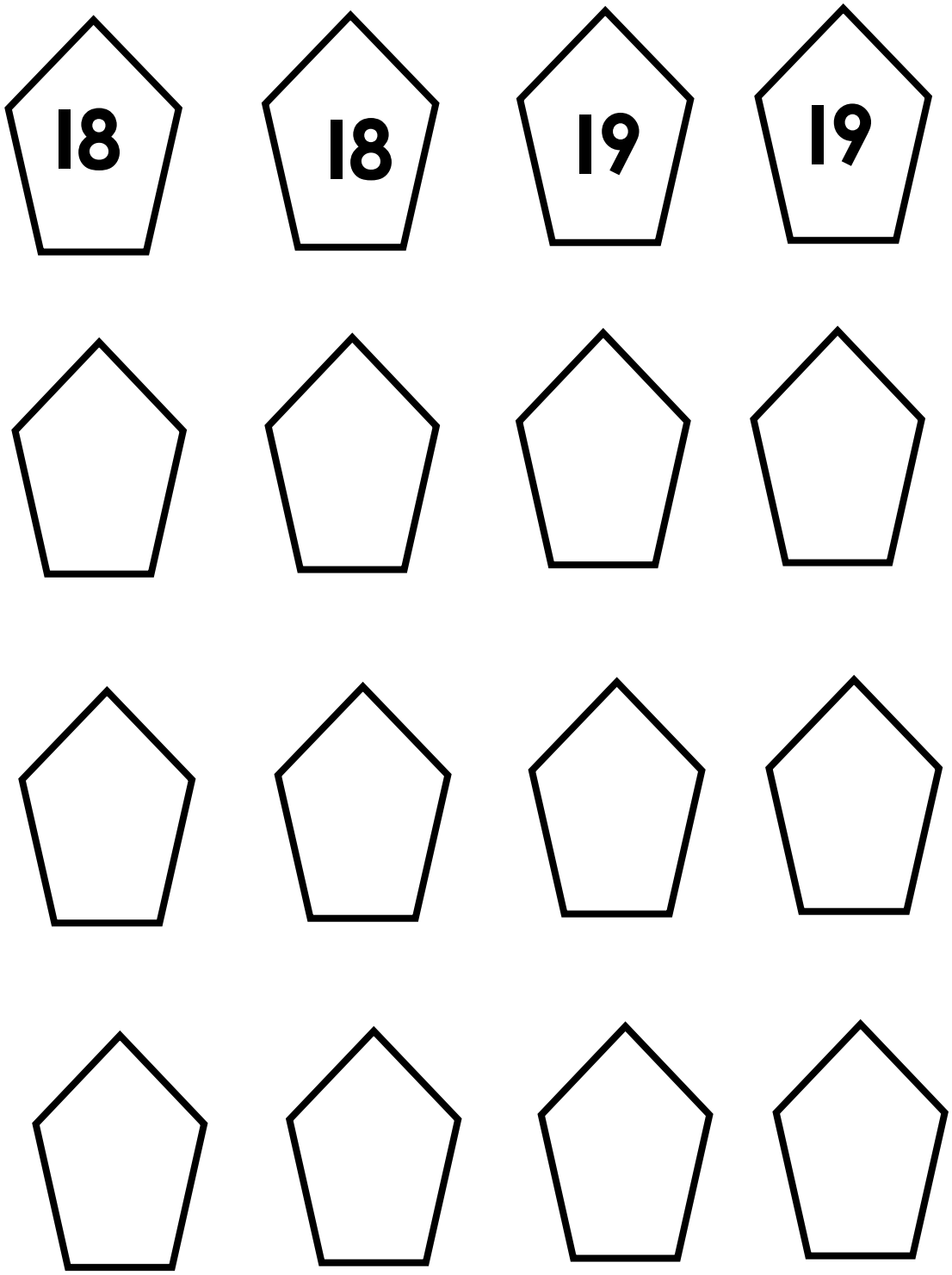

Copy and learn.

10. Count and colour.

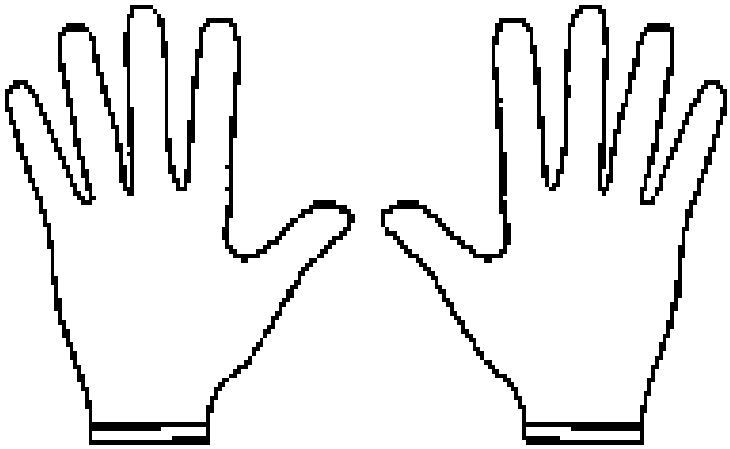

I have _____ fingers.

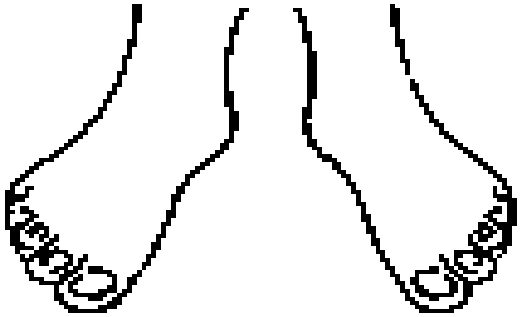

I have _____ feet.

11.

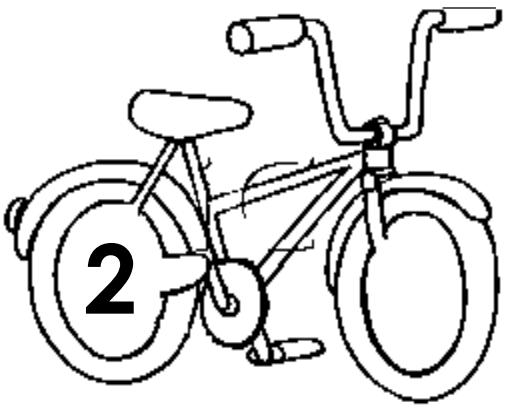

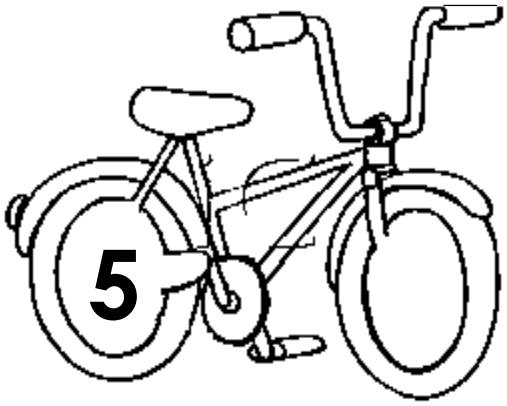

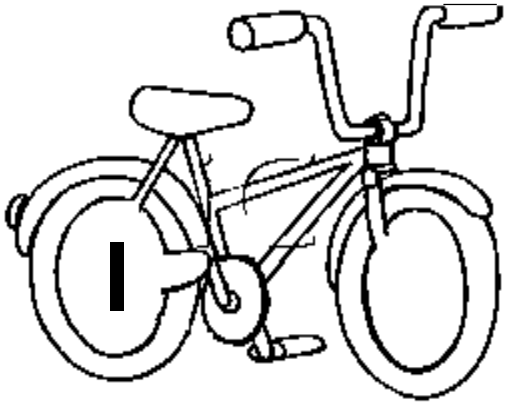

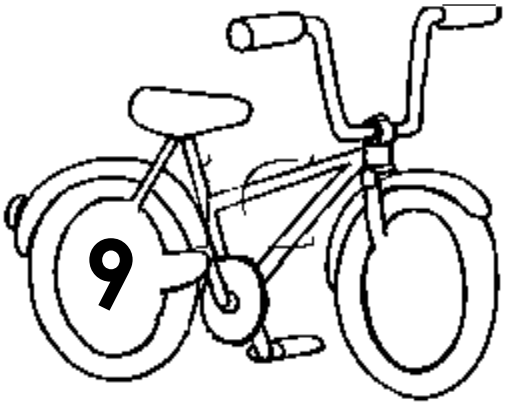

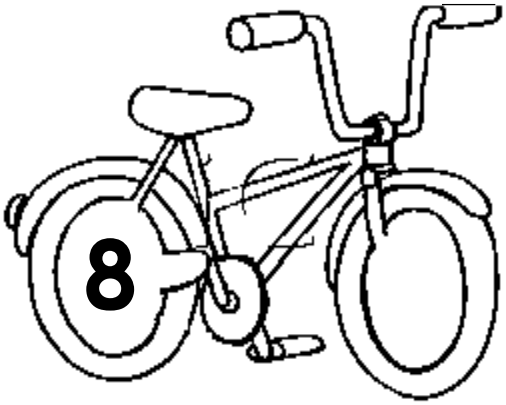

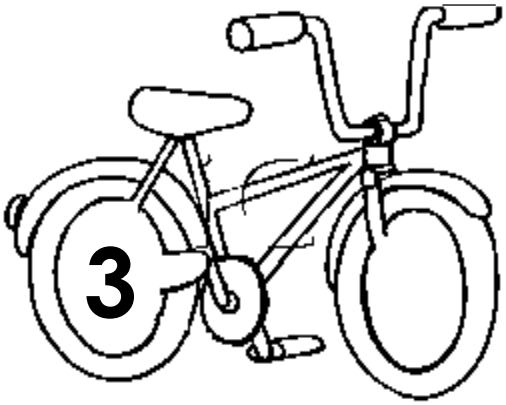

Write the number after.

12. Circle the smaller number.

2 4	3 1	8 7
5 6	10 9	4 6

13. Fill in 1 - 20.

1		3	
5		7	
9		11	
13		15	
17		19	

THE END