MOTHERCARE PREPARATORY SCHOOLS

ASSESSMENT WORK TERM II 2020 (SET 2)

CLASS : BABY

SUBJECT : NUMERACY (LEARNING AREA 4)

NAME : _____

1. **Count and circle the right number.**

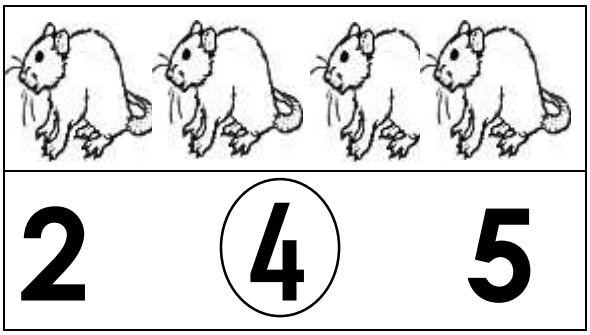

2 4 5

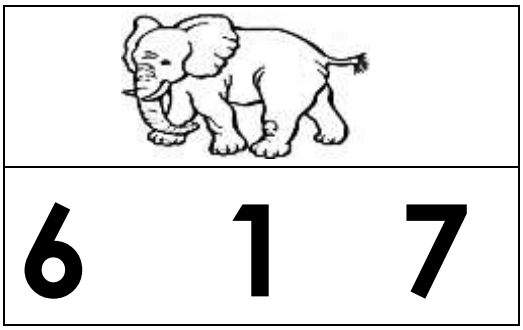

6 1 7

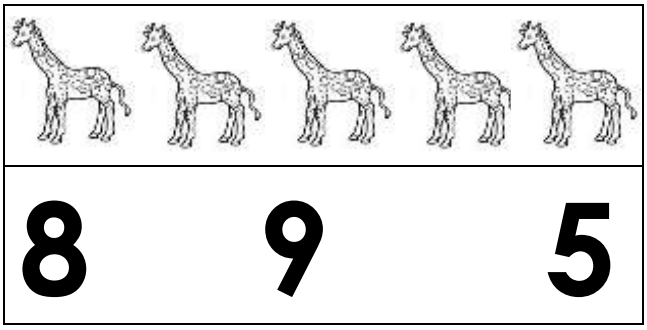

8 9 5

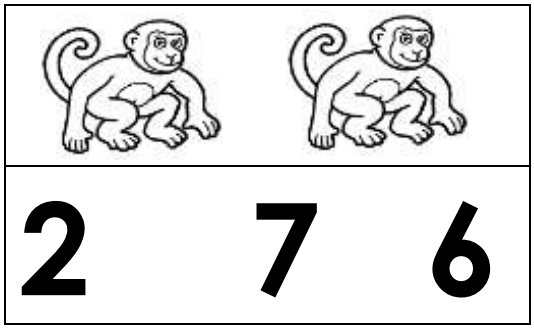

2 7 6

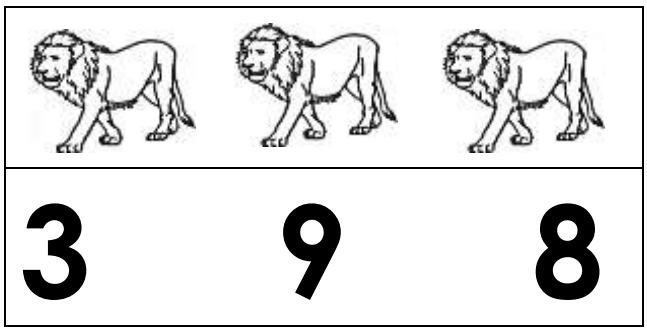

3 9 8

2. **Count and write the same number.**

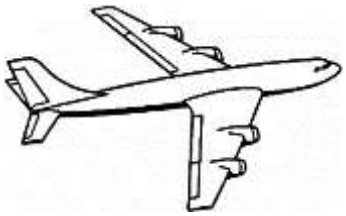

1

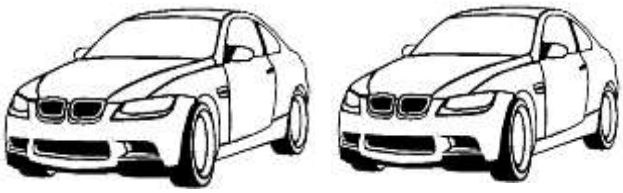

2

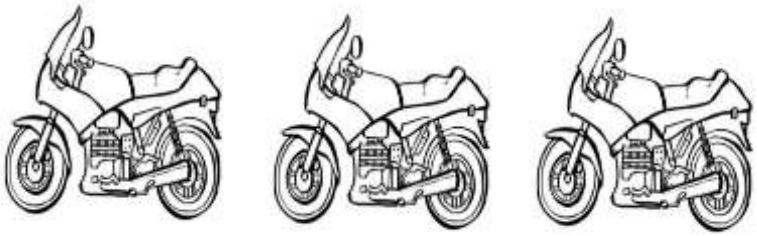

3

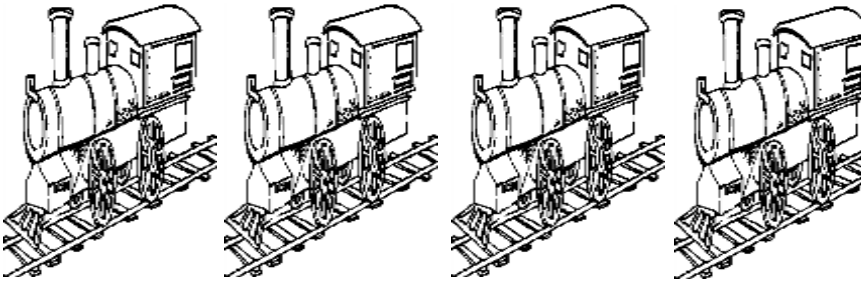

4

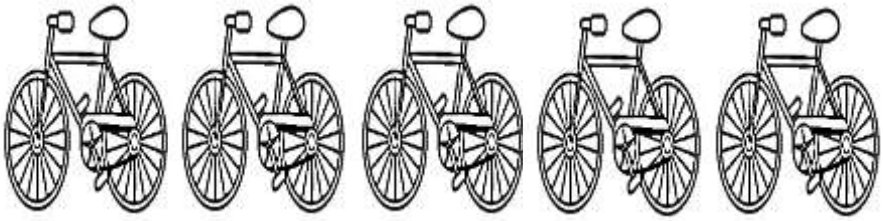

5

3.

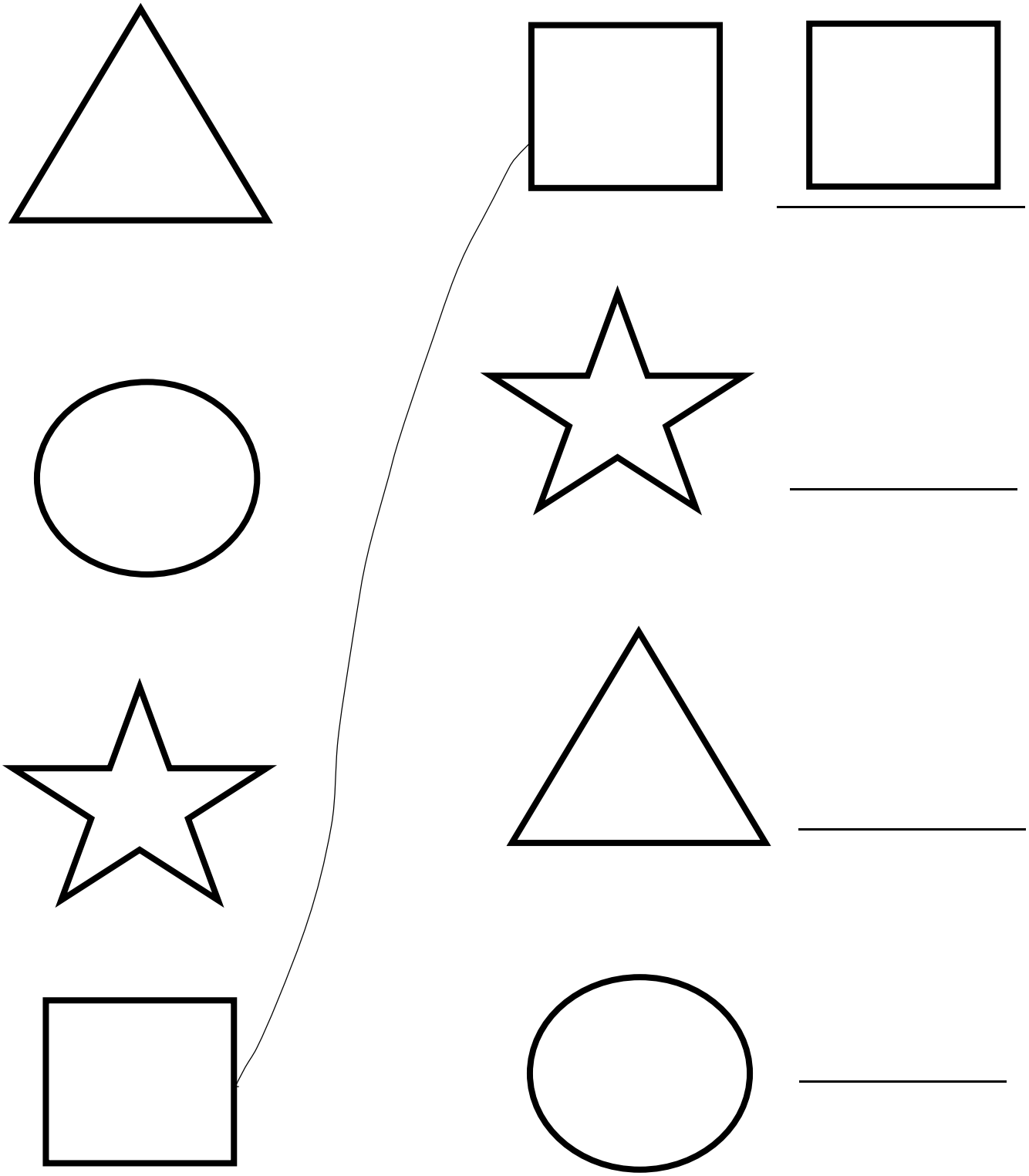

Match and draw the same.

ORAL

4. For how many days do you come to school?
5. How many eyes do you have?
6. Count your hands.
7. How many fingers do you have?
8. How many legs does a hen have?
9. How many horns does a cow have?
10.

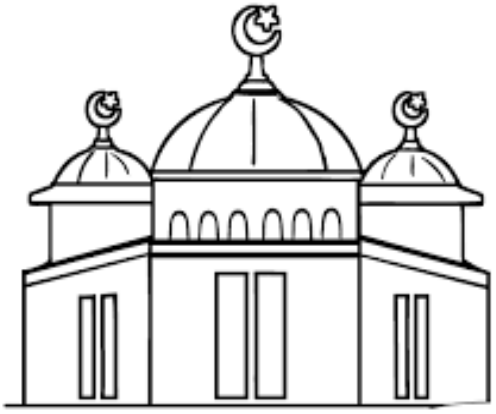

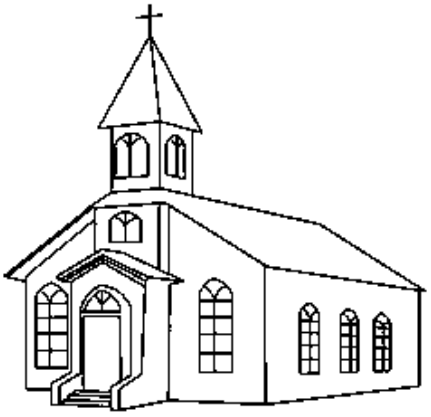

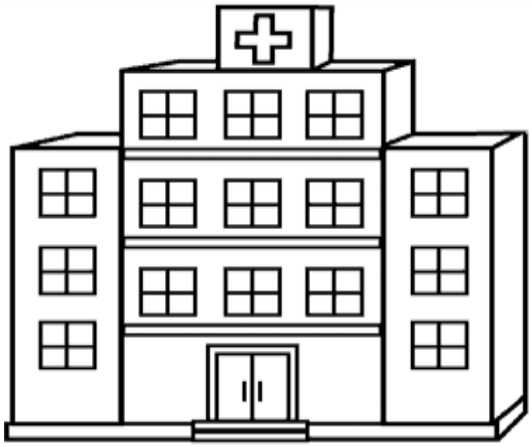

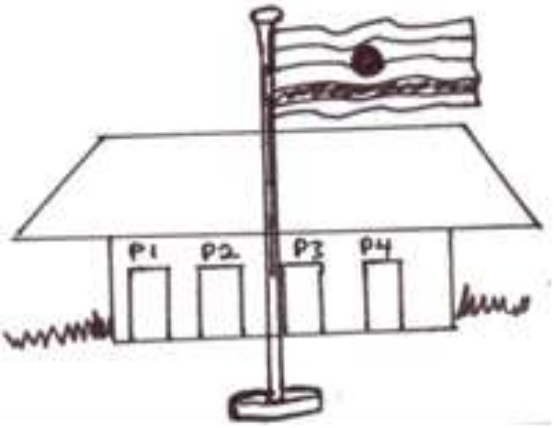

Count these important places.

-The end-