MOTHERCARE PREPARATORY SCHOOLS

TOP CLASS ASSESSMENT WORK TERM II 2020 - SET 2

NUMERACY (LEARNING AREA 4)

Name: _____ Stream: _____

1. Fill in the missing numbers.

a)

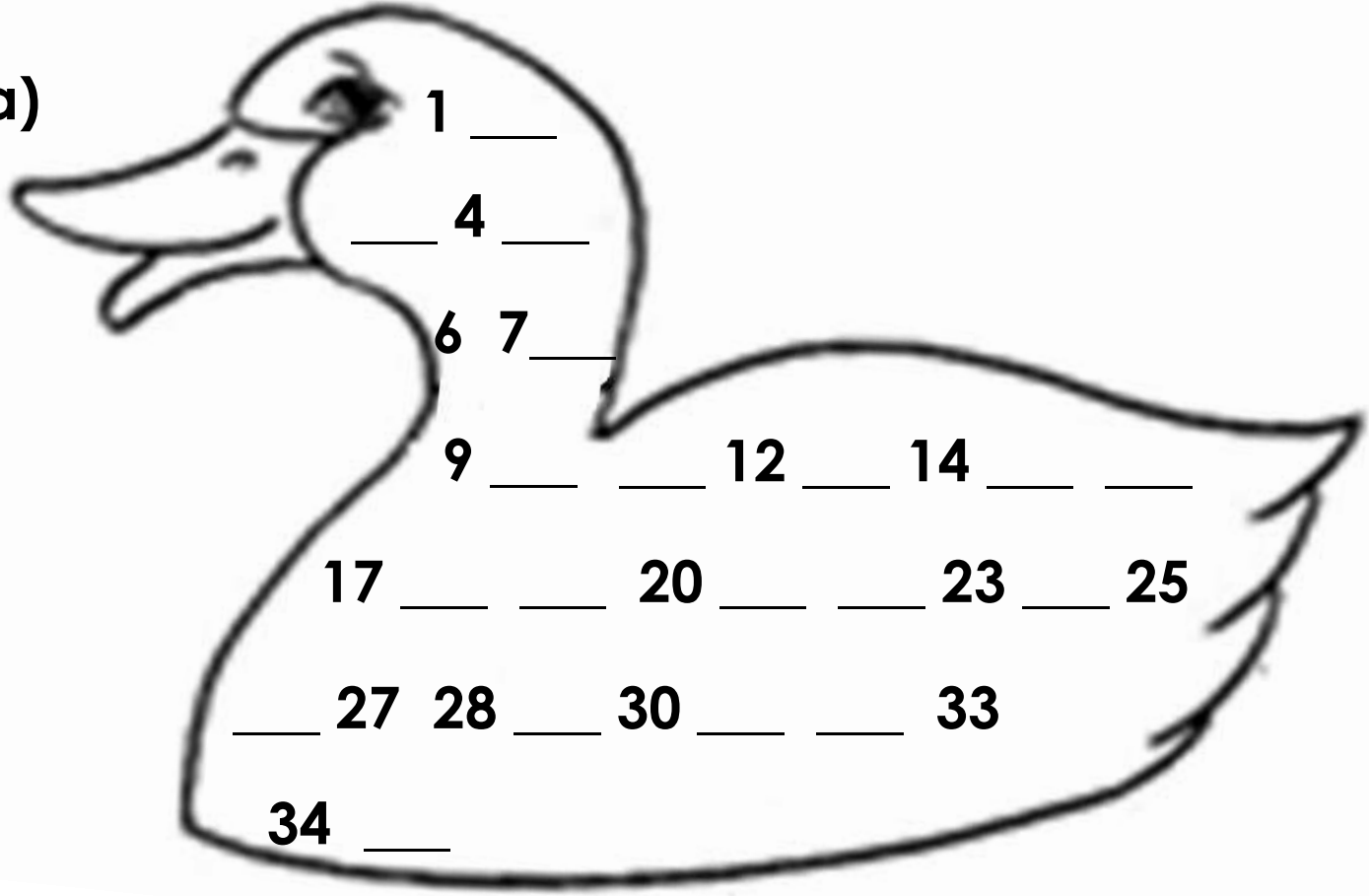

b)

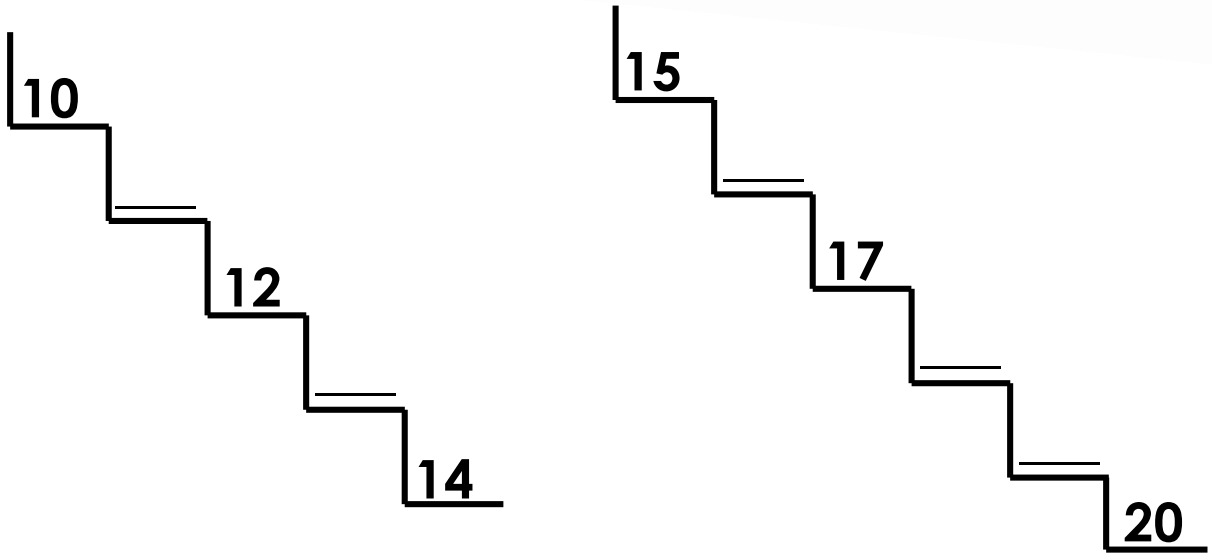

2.

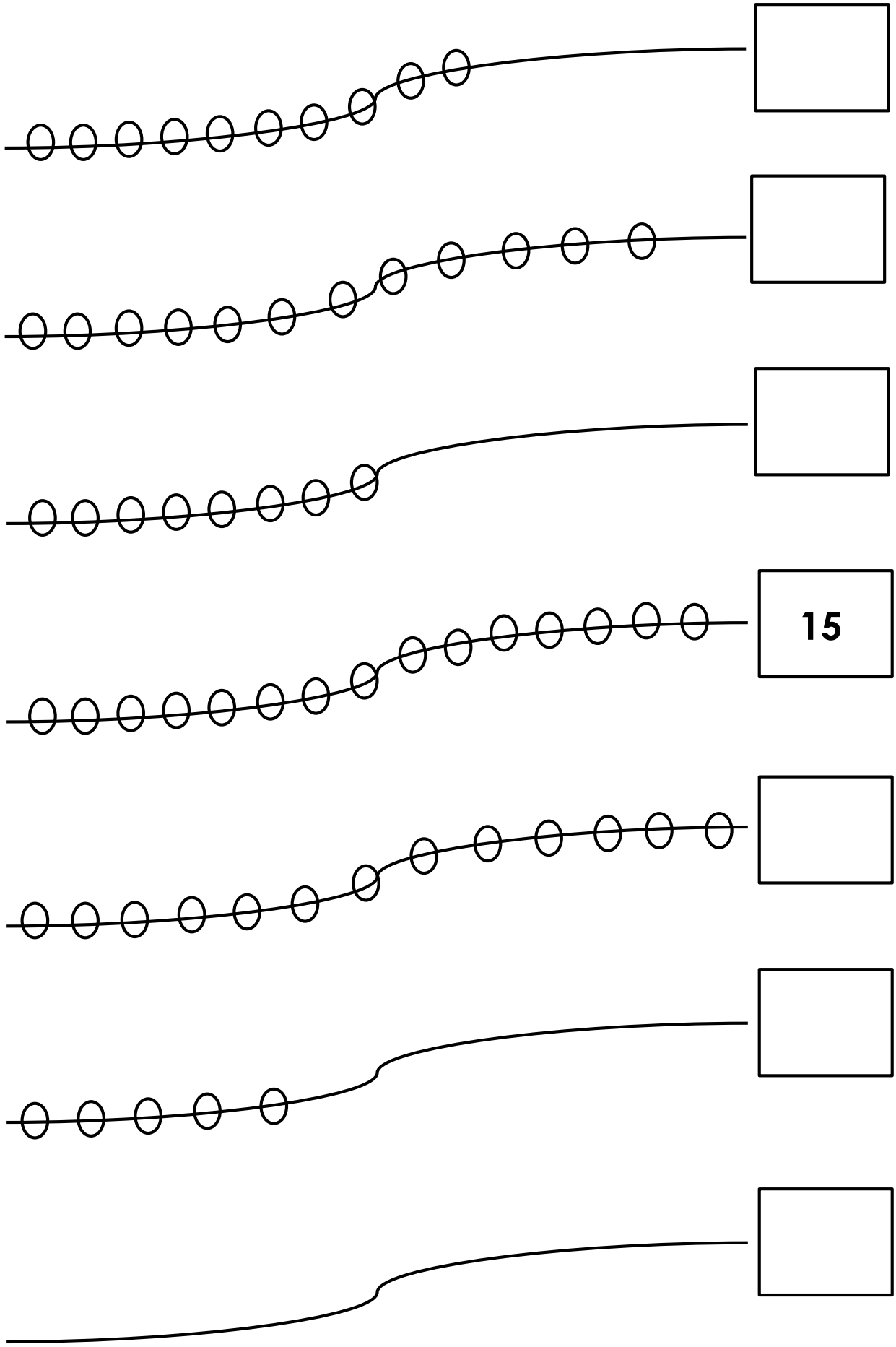

Count the beads and write.

3. Count and write.

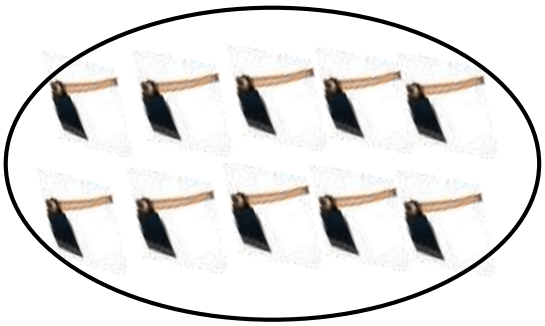

A set of **10** hoes.

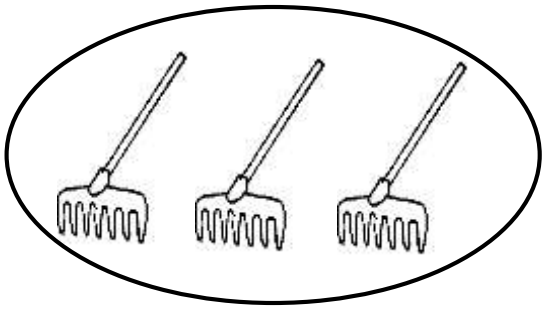

A set of _____ rakes.

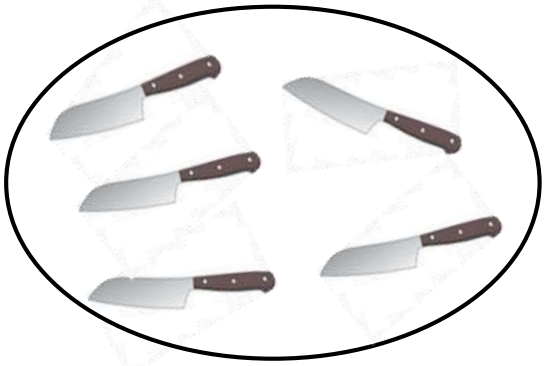

A set of _____ knives.

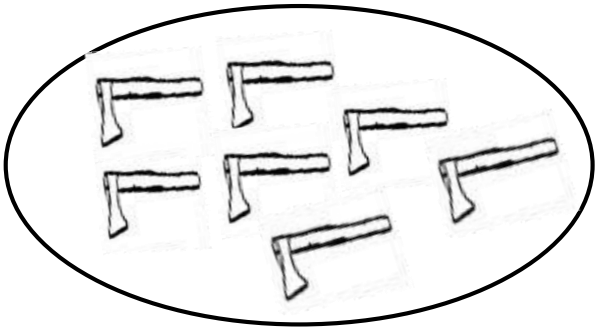

A set of _____ axes.

4.

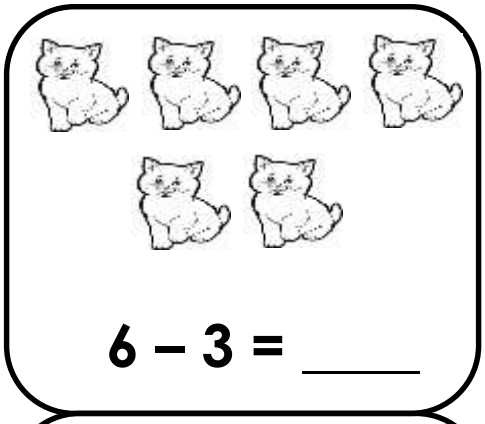

Draw a line to match the question on the left with the correct number of images on the right.

6 – 3 = _____

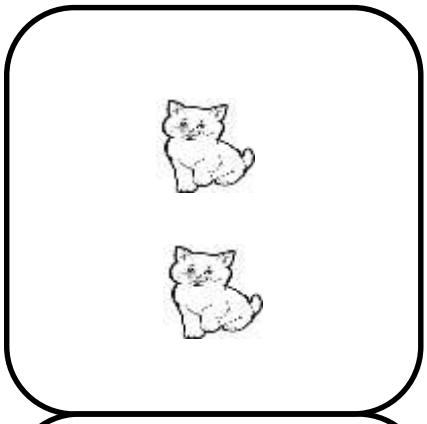

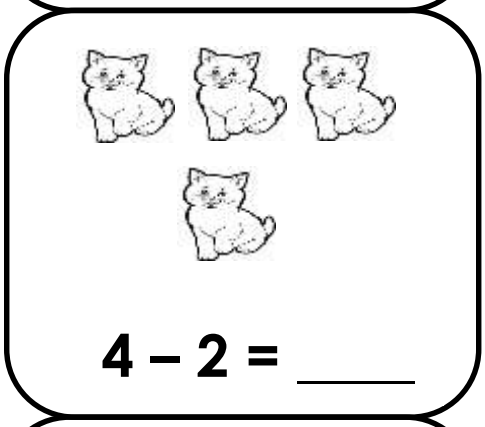

4 – 2 = _____

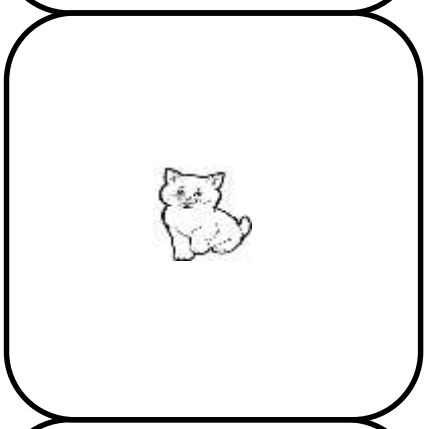

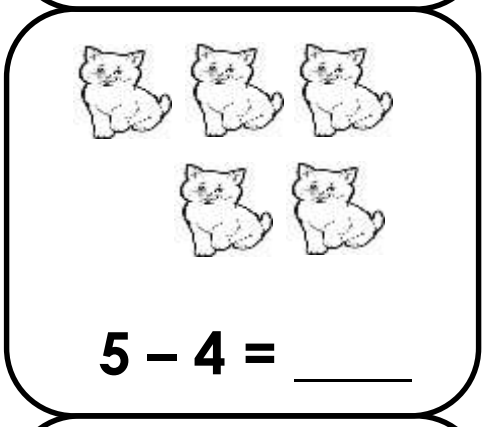

5 – 4 = _____

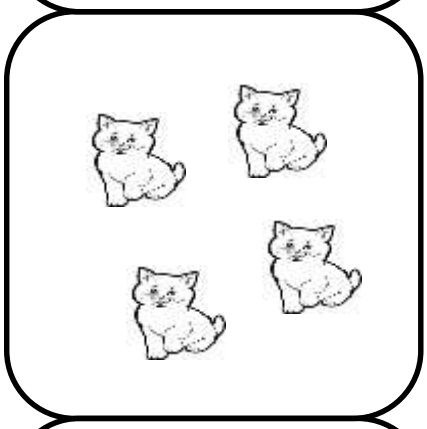

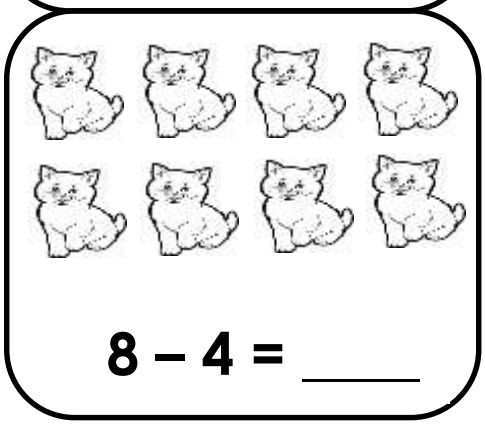

8 – 4 = _____

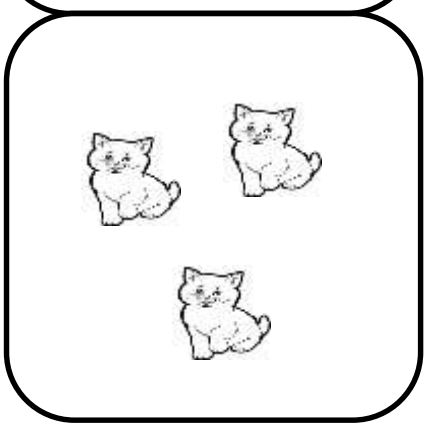

5. Solve the subtraction problems by crossing out the amount to be subtracted. Write the answer.

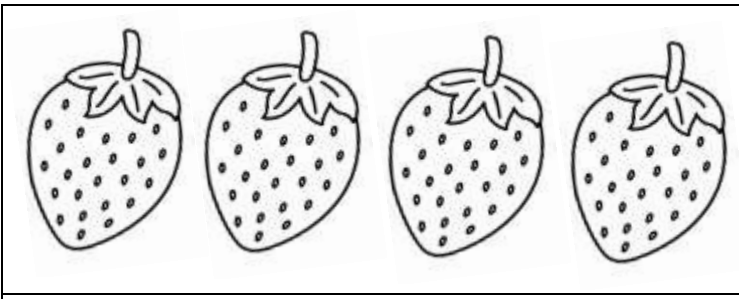	4 – 1 = _____
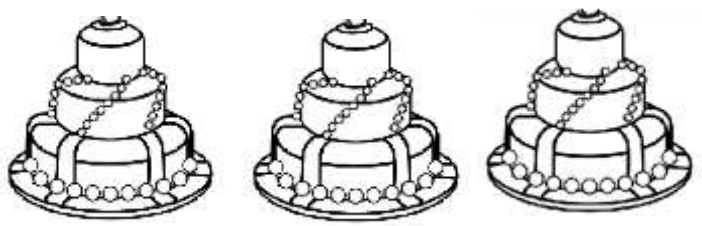	3 – 2 = _____
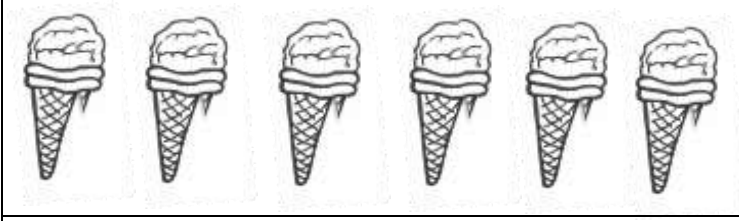	6 – 4 = _____
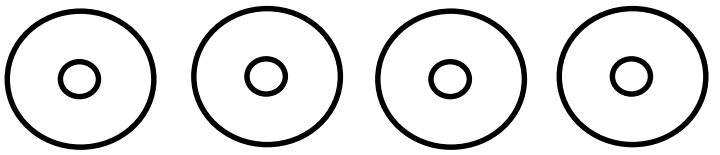	4 – 3 = _____
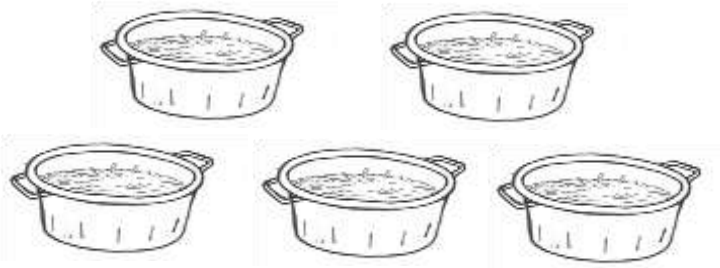	5 – 2 = _____
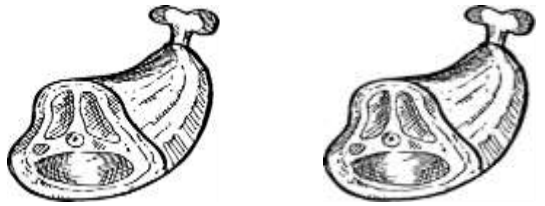	2 – 2 = _____

6. Draw a line from the figure to the words.

1	three	6	six
2	five	7	ten
3	one	8	nine
4	two	9	seven
5	four	10	ten

Fill in the missing letters.

1	o___e	6	s___x
2	___wo	7	___ ___ven
3	t___re___	8	ei___h___
4	___ ___ur	9	n___n___
5	fi ___ ___	10	t___n

7. **<u>Oral</u>**

How many days do you come to school?

How many horns does a cow have?

How many legs does a pig have?

What do we get from a cow?

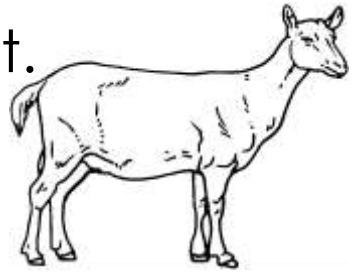

Count the ears of a goat.

-The end-