MOTHERCARE PREPARATORY SCHOOLS
REVISION WORK III -2020
MIDDLE CLASS
NUMERACY (LEARNING AREA 4)

Name :_____Stream:_____

1.

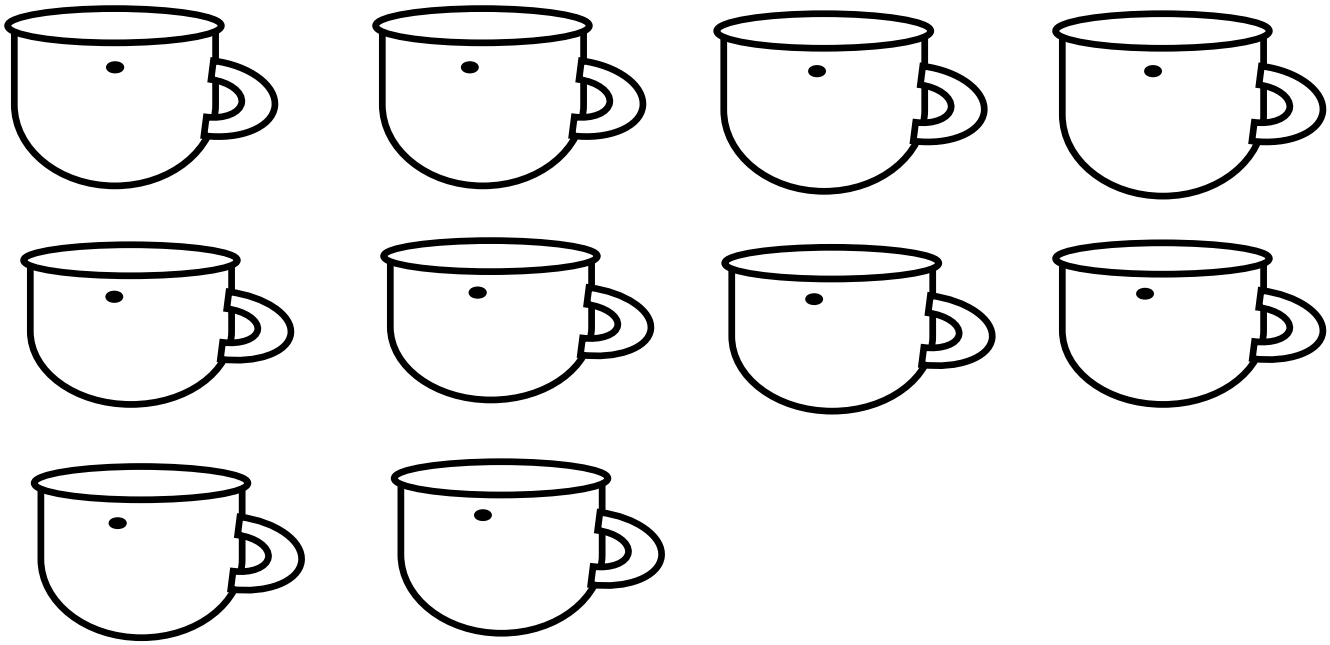

Write the numbers 1 – 10.

2.

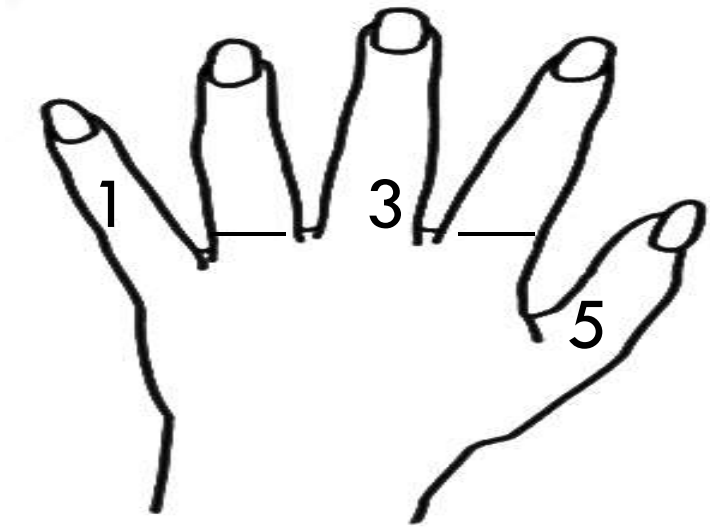

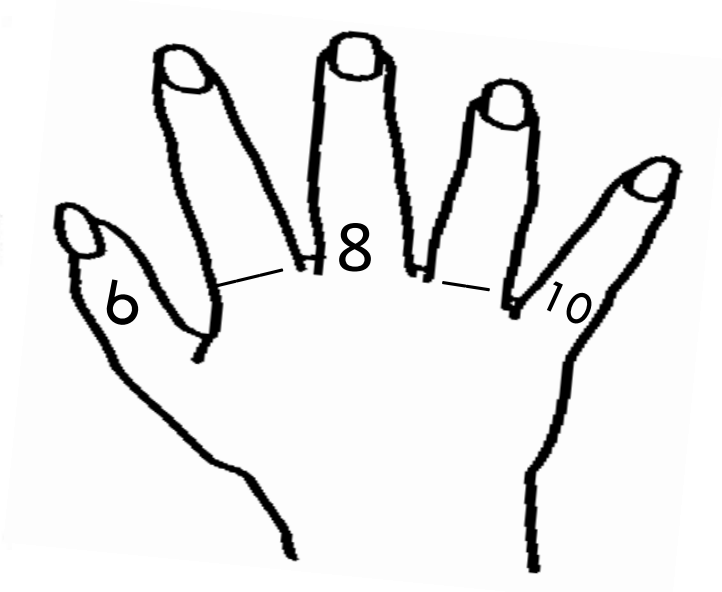

Which number is missing?

3. **Count and circle.**

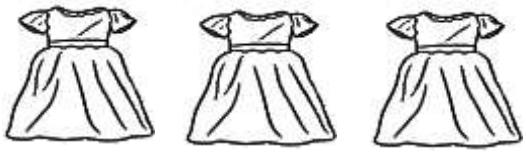	0	3	7
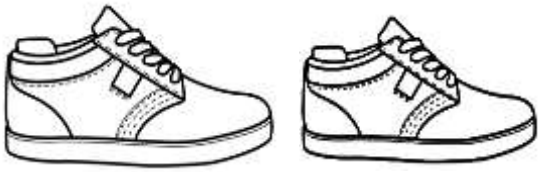	2	1	5
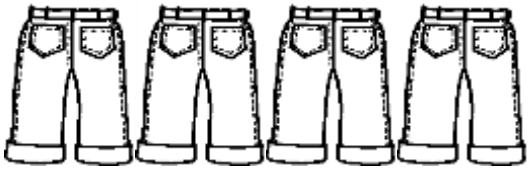	9	7	4
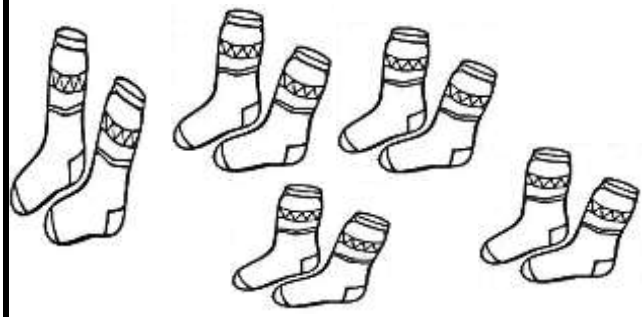	10	1	3
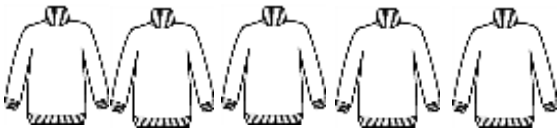	8	2	5
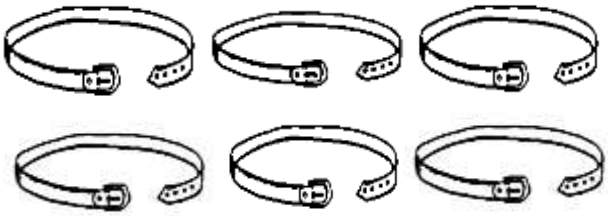	0	6	9

4.

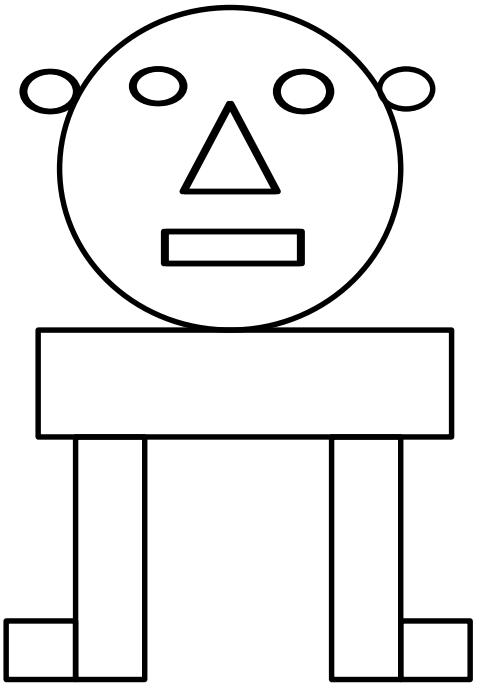

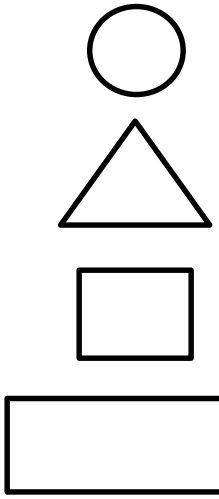

How many?

circles _____

triangles _____

squares _____

rectangles _____

Oral

5. How old are you?
6. For how many days do you come to school?
7. How many sides does a triangle have?
8. What is the last month of the year?
9. How many days make a week?
10. Clap twice.

*******The end*******